Count vertices on 3D shapes

1 How many vertices does each shape have?

a)

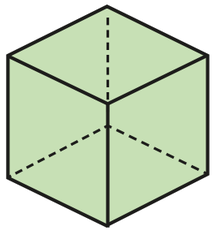

☐ vertices

b)

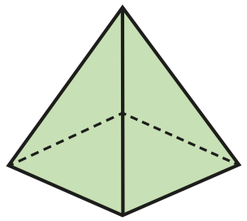

☐ vertices

c)

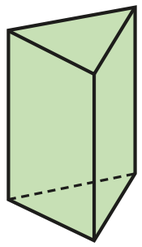

☐ vertices

d)

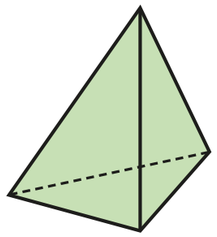

☐ vertices

2 Complete the table.

Shape	Name	Number of vertices
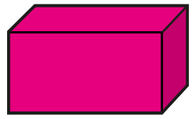		
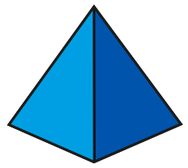		
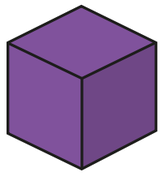		
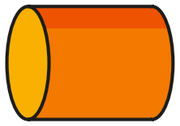		

Write the name of a different 3D shape with no vertices.

_____

© White Rose Maths 2019

3

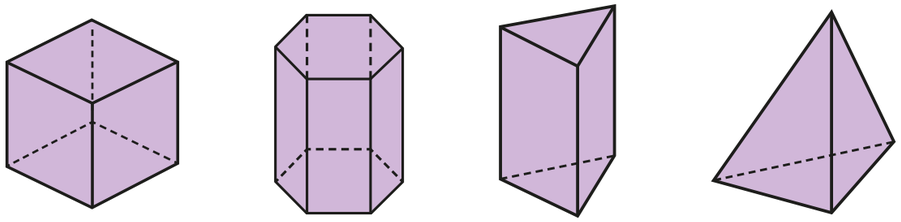

Write the shapes in order of the number of vertices.

Start with the shape that has the fewest vertices.

A B C D

fewest most

_____ _____ _____ _____

4 Complete the sentences.

more fewer

a) A cube has _____ vertices than a sphere.

b) A sphere has _____ vertices than a cone.

c) A triangular prism has _____ vertices than a cuboid.

5

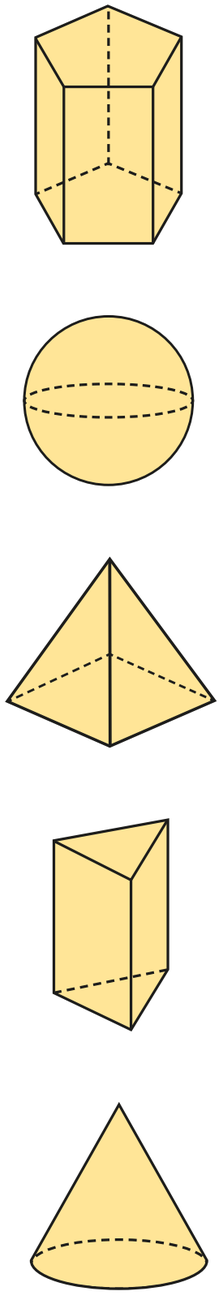

Match each shape to the correct label.

< 5 vertices

= 5 vertices

> 5 vertices

© White Rose Maths 2019