Count edges on 3D shapes

1 How many edges does each shape have?

a)

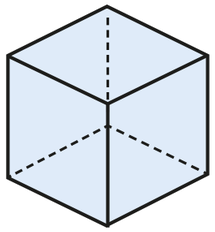

edges

b)

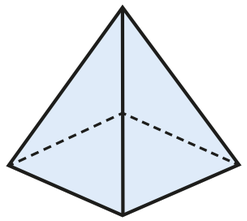

edges

c)

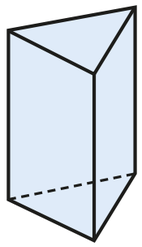

edges

d)

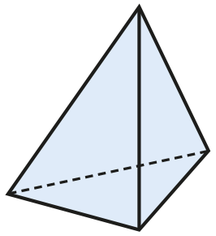

edges

2 Complete the table.

Shape	Name	Number of edges	Number of faces
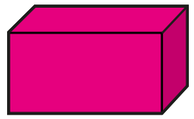			
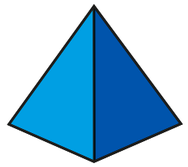			
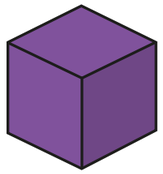			
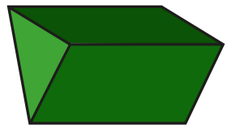			

3

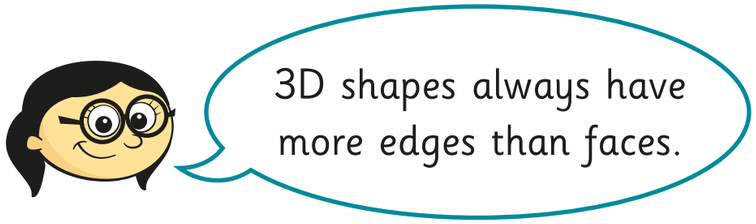

Do you agree? _____

Why?

© White Rose Maths 2019

4

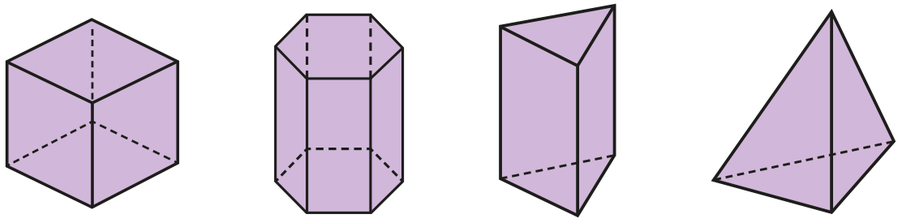

Use the clues to label the shape with the correct letter.

_____ _____ _____ _____

- Shape A has an odd number of edges.
- Shape B has the most edges.
- Shape C has the same number of edges as a cube has faces.
- The edges of shape D are all the same length.

5 Write the name of two 3D shapes that have the same number of edges.

_____ and _____

6

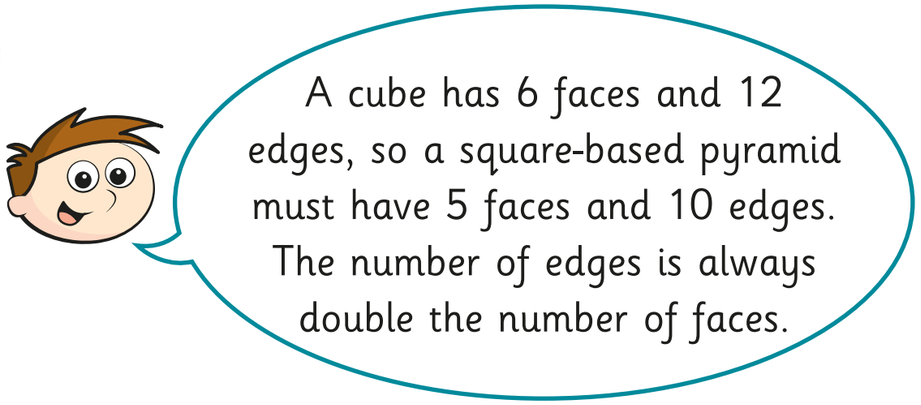

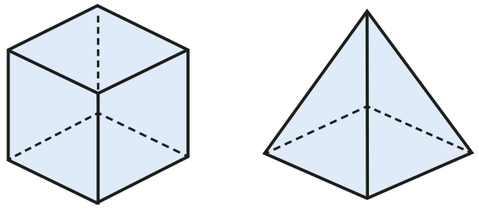

Do you agree with Teddy? _____

Why?

7

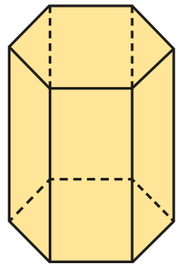

This hexagonal prism has 18 edges.

How many edges do you think a pentagonal prism has?

Why do you think this?

© White Rose Maths 2019