SELECT MONEY

GET READY

White Rose Maths

Is Tiny correct?

1) 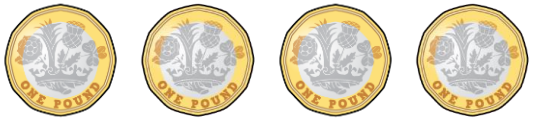

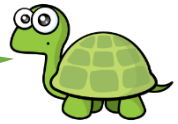

I have 4 £1 coins

2) 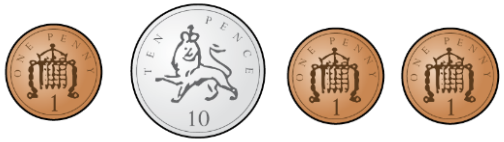

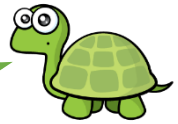

I have three 1p coins and one 10p coin

3) 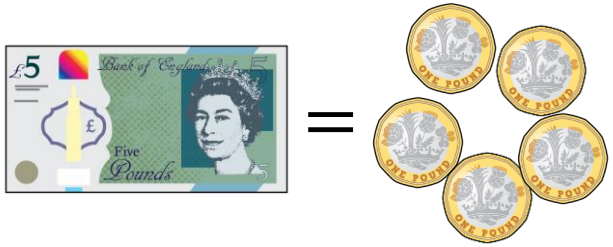

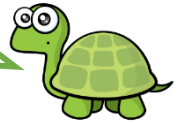

Five £1 coins are equal to one £5 note

4) 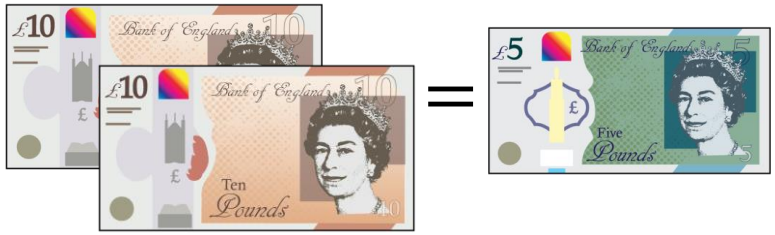

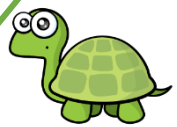

2 £10 notes = 1 £5 note

Is Tiny correct?

1) 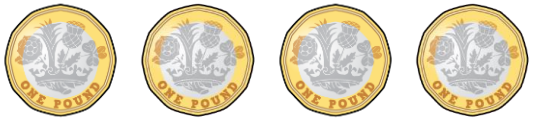

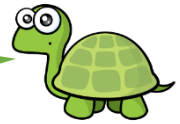

I have 4 £1 coins

2) 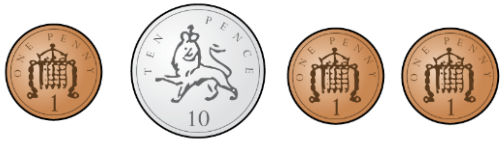

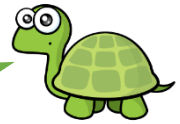

I have three 1p coins and one 10p coin

3) 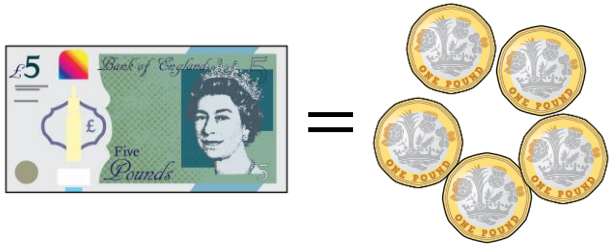

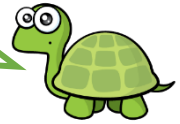

Five £1 coins are equal to one £5 note

4) 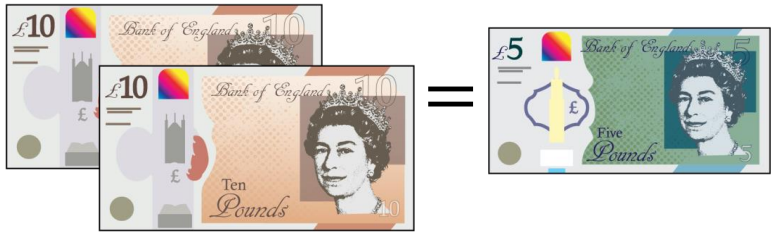

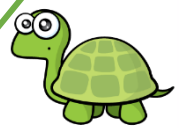

2 £10 notes = 1 £5 note

LET'S LEARN

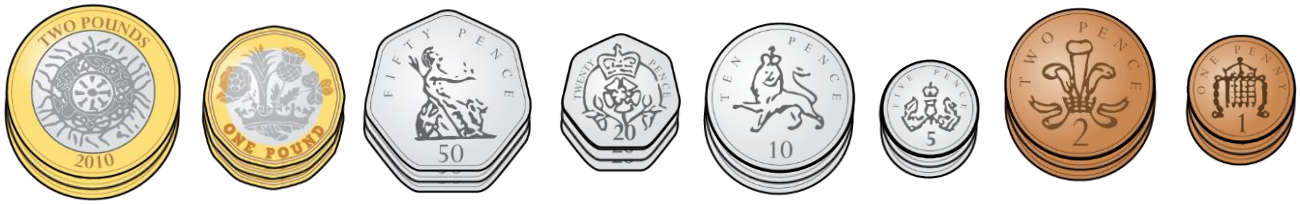

I'd like 27p please

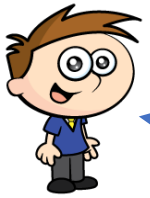

Here's 27p

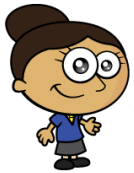

Here's 27p

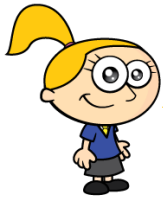

Here's 27p

Have a think

YOUR TURN

Have a go at questions 1 and 2 on the worksheet

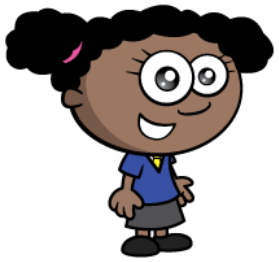

£32 and 64p

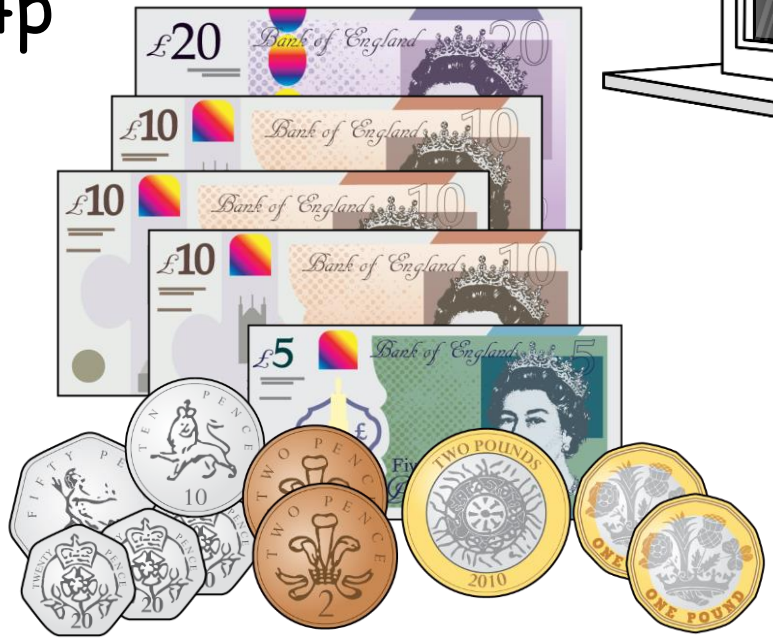

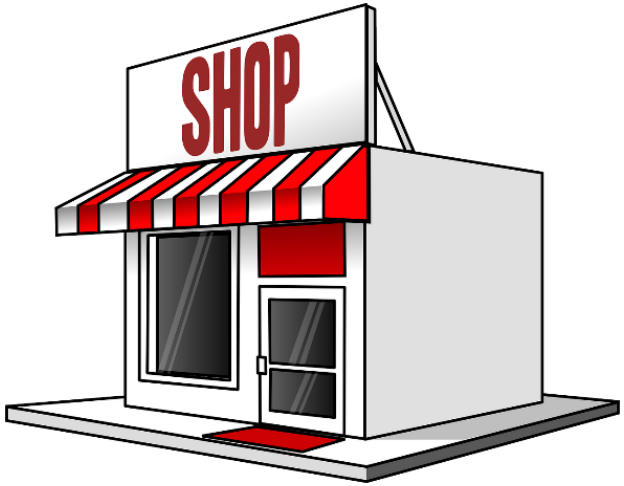

Have a think

YOUR TURN

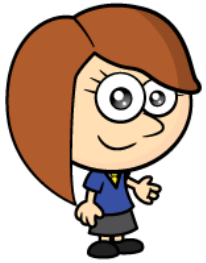

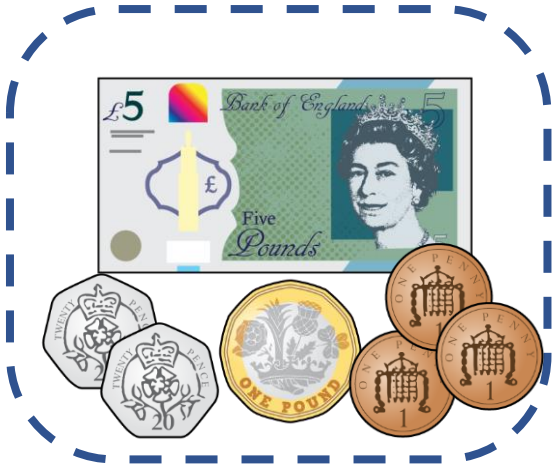

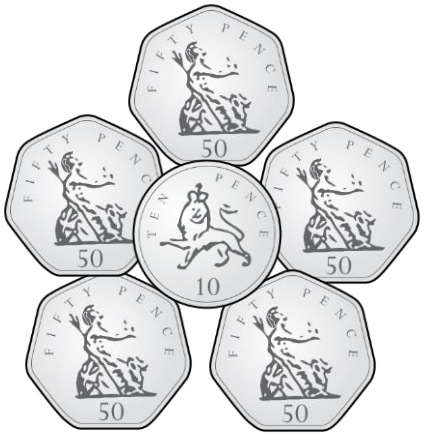

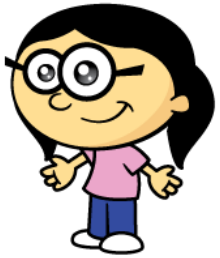

Have a go at questions 3 – 6 on the worksheet

Which one doesn't belong?

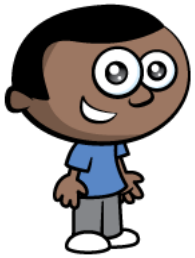

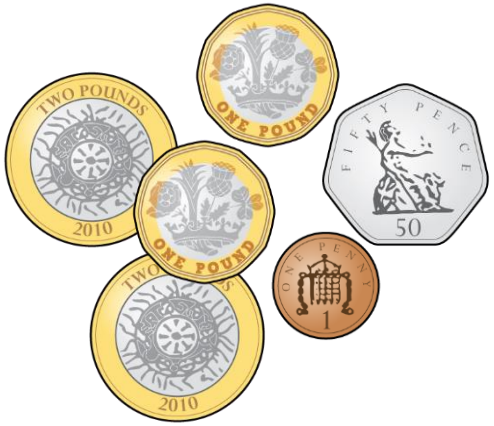

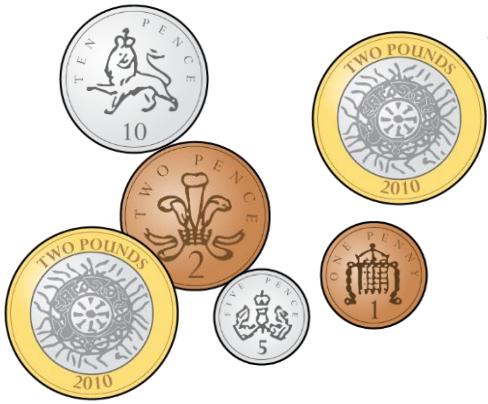

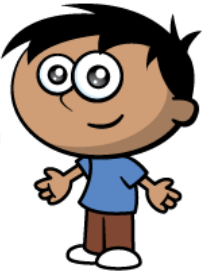

Have a think

YOUR TURN

Have a go at question 7 on the worksheet